3. *PAT*

Dans tous les diagrammes, écrire si le roi noir est mat, pat, ou échec.

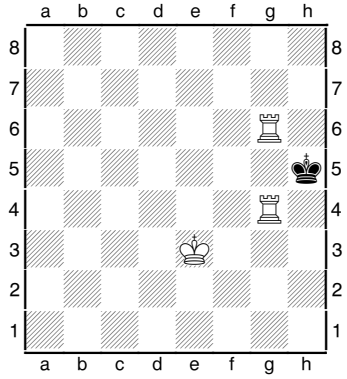

1. _____

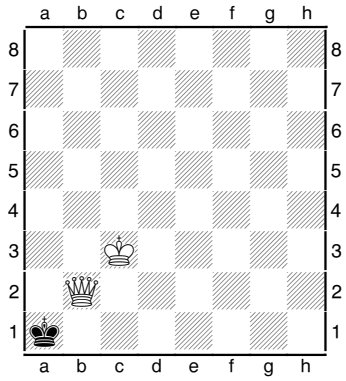

2. _____

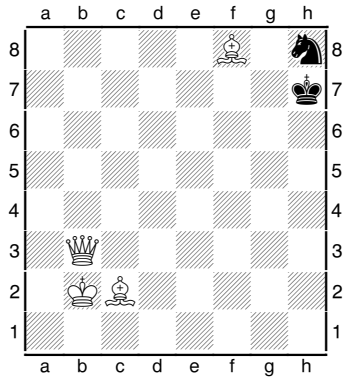

3. _____

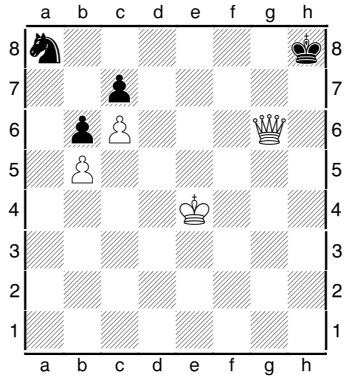

4. _____

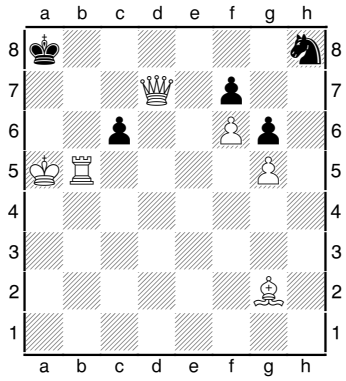

5. _____

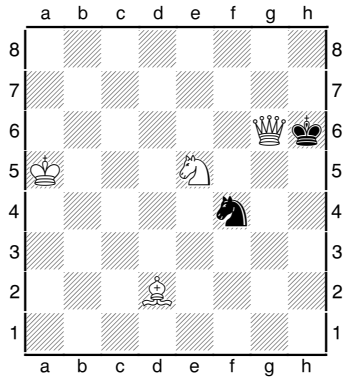

6. _____

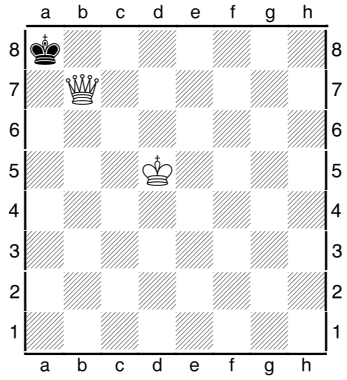

7. _____

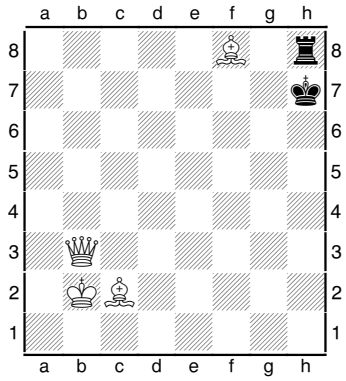

8. _____

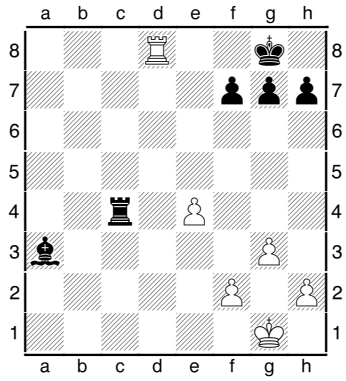

9. _____

NOM : _____